Creature calculations

Day 1 Sheet 1

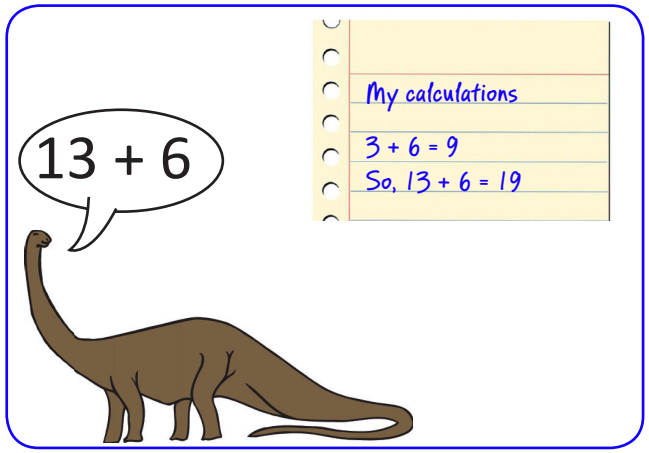

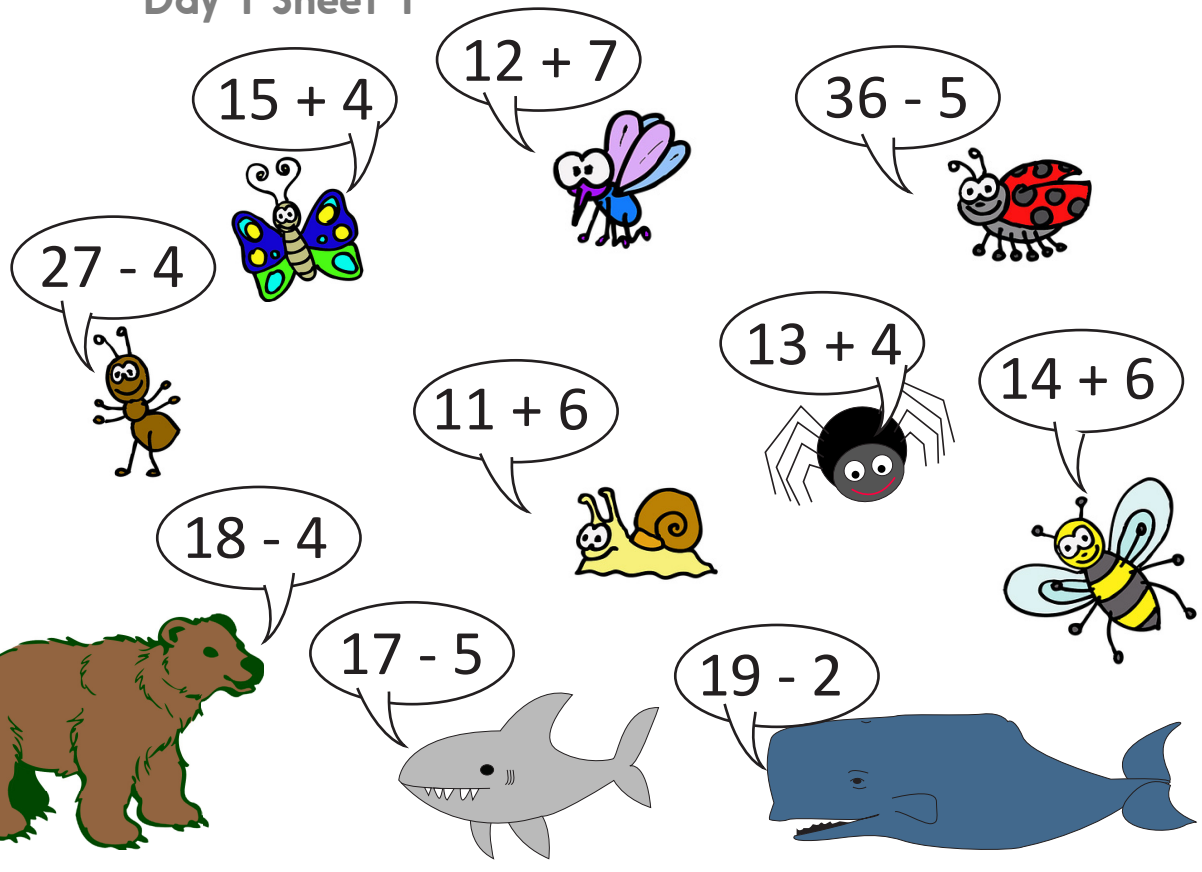

Complete each animal's calculation.

Challenge

Choose one of the add calculations. Write it in the middle of a space.
Draw 8 lines out from it rather like a spider. Now write a sum which is easy because it uses the fact in the middle.
Do this for each line, writing a different sum each time.

Example:

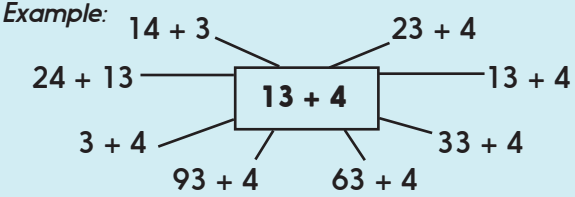

Creature calculations

Day 1 Sheet 2

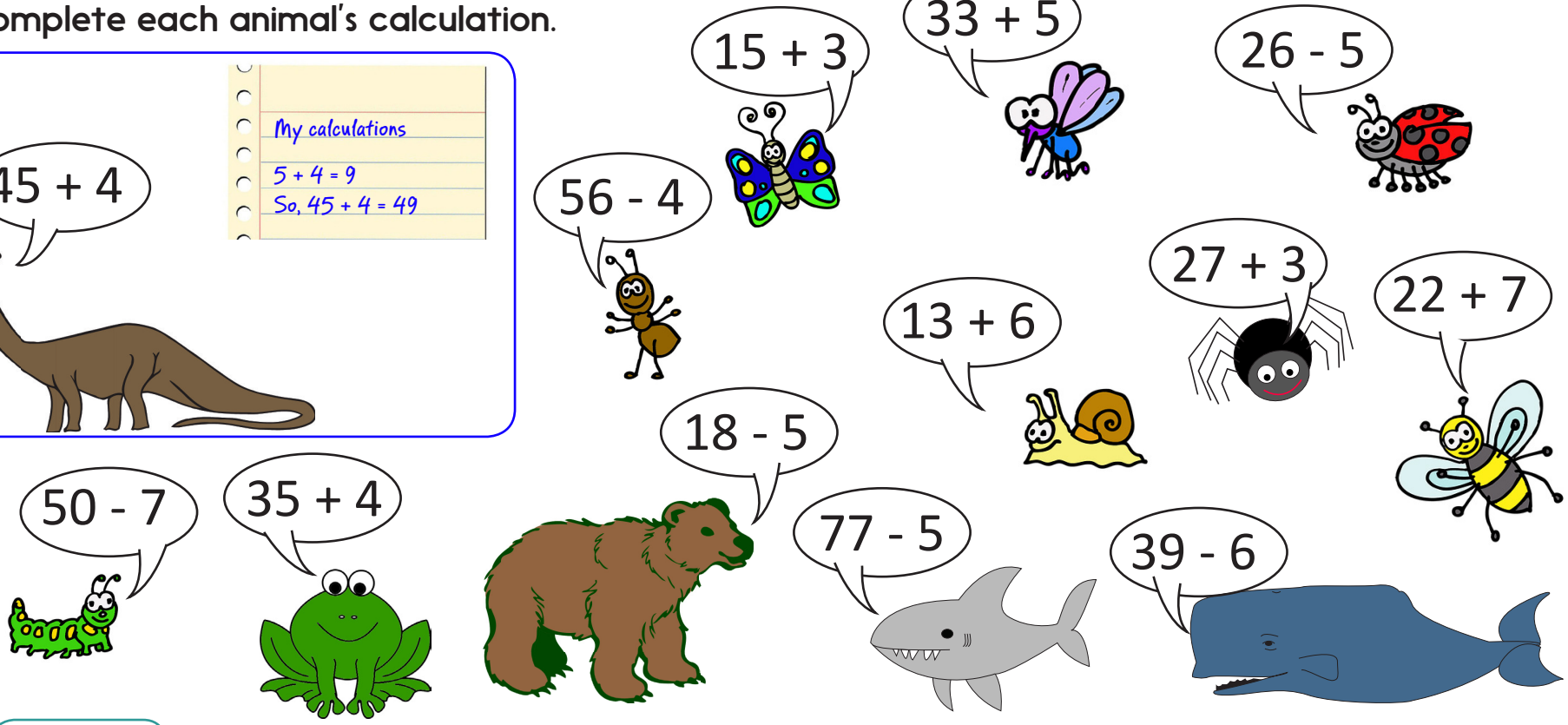

Complete each animal's calculation.

Challenge

Mary says she added 4 to 22 a lot of times and she got to another number with 2 digits the same. How many times did Mary add 4?

Card Race

Day 2 Sheet 1

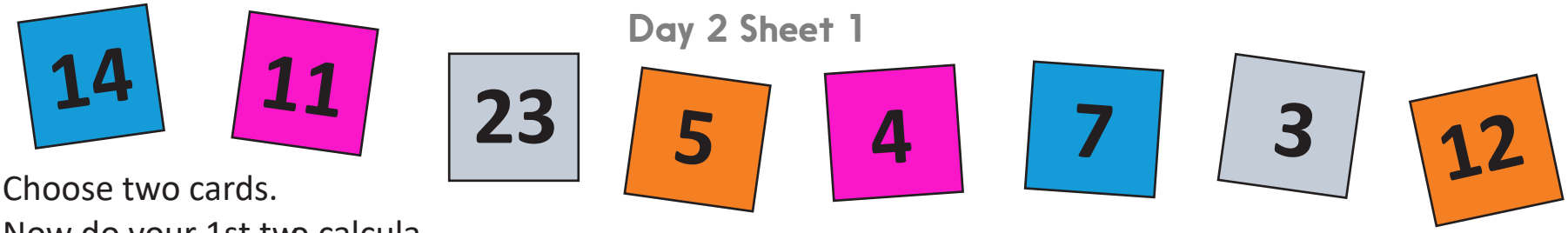

- Choose two cards.
- Now do your 1st two calcula
  - a) Add the two numbers. Recor op space.
  - b) erence between the numbers. Record the subtr
- erent pair of cards for the 2nd pair of alcula
- Challenge yourself to win a cup!

1st pair of calcula	2nd pair of calcula	3rd pair of calcula	4th pair of calcula	5th pair of calcula	6th pair of calcula	7th pair of calcula	
a) 11 + 5 = 16	a)	a)	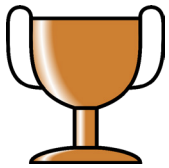				
b) 11 - 5 = 6	b)	b)					
			a)	a)	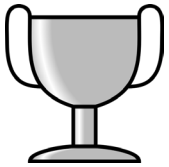		
			b)	b)			
					a)	a)	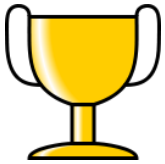
					b)	b)	

Four in a row

Day 2 Sheet 2

Work in pairs.

- Pick a question to solve. Write it in your book.
- Your partner checks it.
- If it is correct, place a counter on that square.
- Take turns answering questions.
- The aim of the game is t t to get 4 counters of the same colour in a row.

21 + 3	76 - 6	66 - 3	90 + 9	20 + 5	47+ 3
22 + 6	97 - 3	44 + 4	33 + 6	49 - 5	65 - 3
64 - 4	40 + 5	92 + 6	19 - 5	23 + 5	60 + 1
80 + 3	57 - 3	34 - 4	23 + 3	77 - 5	27 - 6
78 - 6	30 + 9	40 - 5	10 + 6	38 - 8	22 + 5
35 + 5	65 - 5	92 - 2	59 - 4	42 + 3	100 - 10