Maths - Monday W.B. 25.01.21

WALT identify and name 3D shapes.

These have been paired up incorrectly! Cut out the shapes and names.
Match the shape to the correct name and stick them in your book.

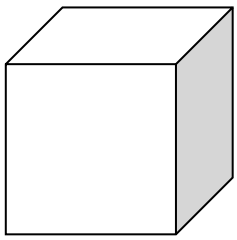	cylinder
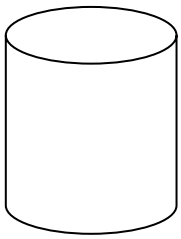	cube
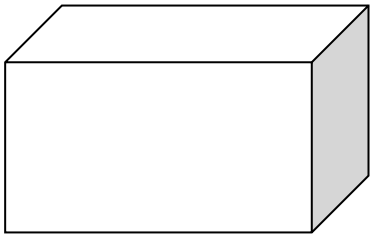	cone
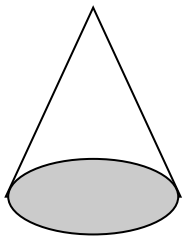	sphere
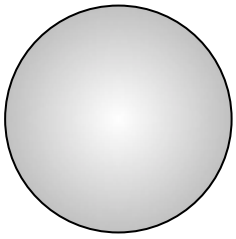	cuboid